Oak Park Elementary School District 97

MATH NEWS

Grade 5 | Module 6 | Topic A | Coordinate Systems

Welcome

This document is created to give parents and students a better understanding of the math concepts found in the Eureka Math (© 2013 Common Core, Inc.) that is also posted in the Engage New York material taught in the classroom. Grade 5 Module 6 of Eureka Math (Engage New York) covers Problem Solving with the Coordinate Plane. This newsletter will discuss Module 6, Topic A. In this this topic students are introduced to the concept of a coordinate as describing the distance of a a point on the line from zero. Students will also describe given points using coordinate pairs, and then use given coordinate pairs to plot points.

Objectives

- Construct a coordinate system on a line.
- Construct a coordinate system on a plane.
- Name points using coordinate pairs, and use the coordinate pairs to plot points.
- Investigate patterns in vertical and horizontal lines, and interpret points on the plane as distances from the axes.

Important Information

Words to Know

- coordinate plane
- coordinate
- midpoint
- *x*-axis
- *y*-axis
- origin
- coordinate pair or ordered pair

Things to Remember

Coordinate: The distance from zero to the point

Coordinate Plane: The plane determined by a horizontal number line, called the *x*-axis, and vertical number line, called the *y*-axis, intersecting at a point called the origin. Each point in the coordinate plane came be specified by an ordered pair or coordinate pair of numbers.

Coordinate Pair or Ordered Pair: Two numbers that are used to identify a point on a plane; written *(x,y)* where *x* represents a distance from 0 on the *x*-axis and *y* represents a distance from 0 on the *y*-axis

Origin: The point at which the *x*-axis and the *y*-axis intersect, labeled (0, 0) on the coordinate plane

Midpoint: The half-way point on a line segment

Examples

Example 1

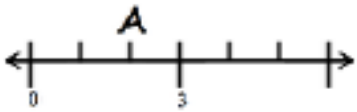

Directions: Plot A so its distance from the origin is 2.

You need to figure out the value of each tic mark that is not labeled. You can determine the value of each is 1. Start at zero and move 2 units to the right. Plot your point above the correct tic mark.

Example 2

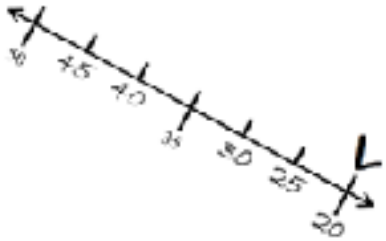

Directions: Plot L so its distance from the origin is 20.

First you need to figure out the value of each tic mark that is not labeled. From 35 to 50 there is a difference of 15. Divide the 15 by 3 (3 sections between 35 and 50) and you get 5. *(Cont.)*

So each tic mark changes by 5.

Once you find the vile of each tic mark you can then place the letter L on the line.

Example 3

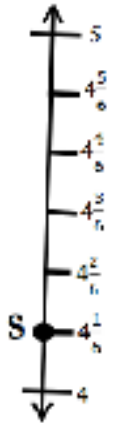

Directions: What is the coordinate of Point S?

First find the value of each tic mark. Since there are 6 spaces between 4 and 5, each tic mark would represent 1/6.

When moving from the origin, the coordinate for Point S is 4 1/6.

Plotting a Coordinate Pair

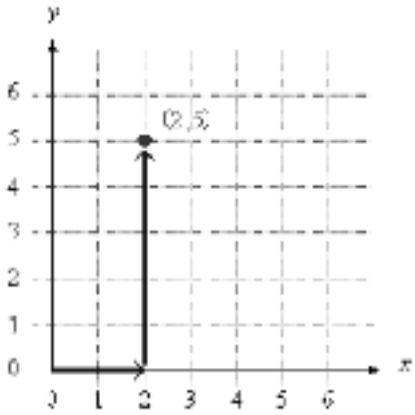

Directions: How would you plot the point (2, 5) on the coordinate grid?

Start at the origin and move 2 units over on the x-axis. Then move 5 units up on the y-axis.

(x, y) = (2, 5)

Identifying a Point on a Coordinate Grid

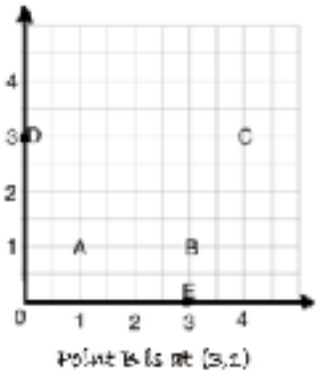

Directions: Find the coordinate pair for Point B.

Start at the origin and move along the x-axis. You will move 6 spaces on the x-axis to get to 3 units.

(Cont.)

(each space equals ½ unit.)

Then move up 2 spaces on the y-axis to get to the 1 unit. (Each space equals ½ unit.)

Use the Coordinate Plane to Answer

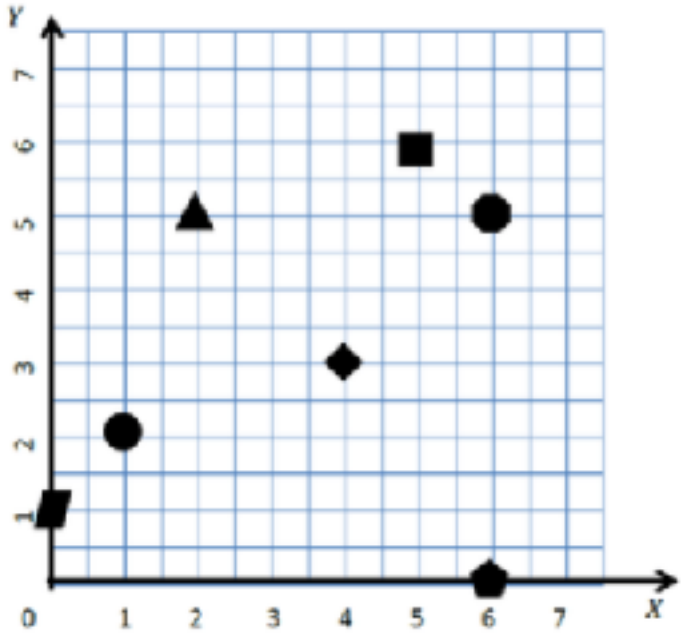

Directions: Tell the shape at each location.

a. Tell what shape is 2 units from the *y*-axis and explain how you determined the answer.

I determined that each space is ½ unit from the y-axis so I had to move 4 spaces to equal 2 units and the triangle is at that location.

b. Which shape has an *x*-coordinate of 0?

The parallelogram has an x-coordinate of 0.

c. Which shape is 4 units from the *y*-axis and 3 units from the *x*-axis?

The rhombus has the coordinate pair of (4, 3) since it is 4 units from the y-axis and 3 units from the x-axis.

Patterns in Coordinate Planes

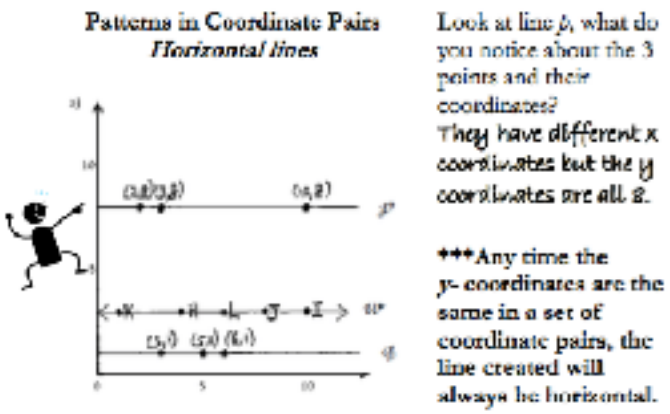

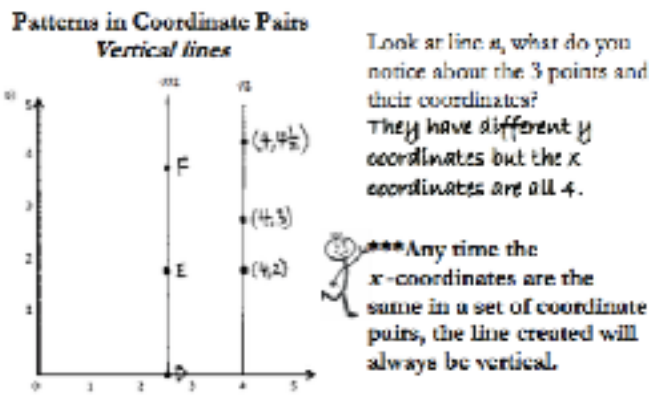

District Mathematics Website

Be sure to visit our District 97 5th Grade Math Resources Website. It has a ton of resources that can further assist your 5th Grade Family! Some of the specific elements are detailed below.

Website: http://op97mathgrade5.weebly.com/module-6.html

Homework Helper

Would you like written homework help specific for each lesson in this Topic? Click below to access it!

Website: http://op97mathgrade5.weebly.com/uploads/2/2/9/1/22918938/homework_helper-grade_5_module_5.pdf

Video Help

Flipped learning is a great way to review topics that your student is learning in the classroom. The following are links to videos that give detailed explanations for each lesson in this topic.

Website: https://www.tes.com/lessons/bcPPHsGWEasaFw/video-help-module-6

Module 6 Parent Tips

Eureka Math has created a guide to this Module specifically for parents. Click below to access it!

Website: http://op97mathgrade5.weebly.com/uploads/2/2/9/1/22918938/eureka_math_module_6_parent_tip_sheet.pdf